2年 10 (1)	Shape of a Box	＿＿年 ＿＿組 名前

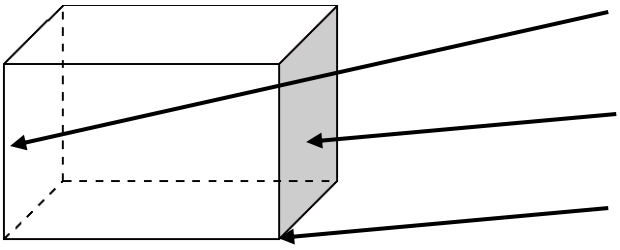

Write the names of the parts of the box the arrows are pointing to.

(　　)

(　　)

(　　)

Choose which will become a box when assembled.

(あ)

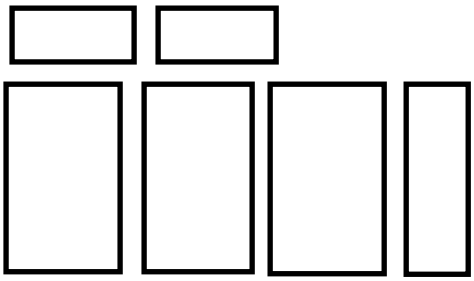

(い)

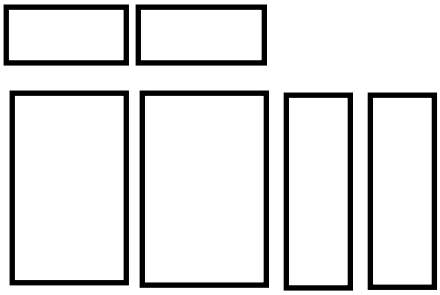

(う)

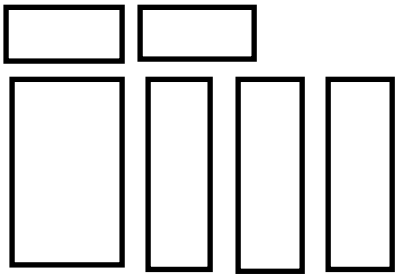

(え)

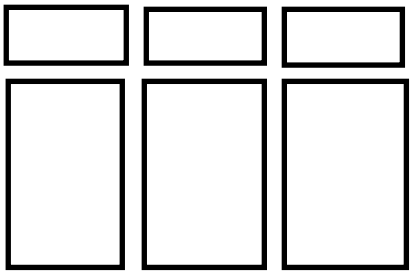

2年 10 (2)	Shape of a Box	___年 ___組 名前

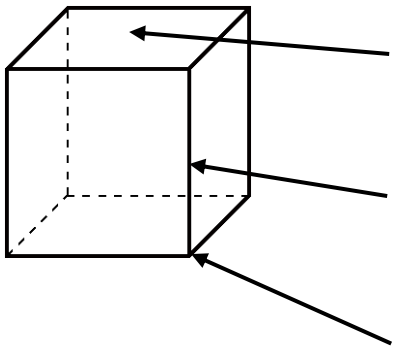

The figure below shows a shape of a die.

This is called the (　　), and there are (　　) of the same shape.

This is called the (　　), and there are (　　) of the same length.

This is called the (　　), and there are (　　) of them.

Choose everything that you can use to make a box.

(あ)

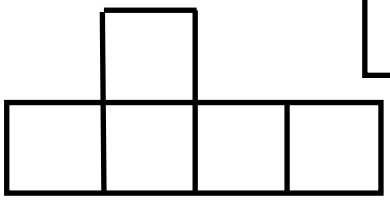

(い)

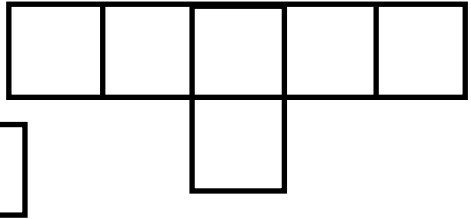

(う)

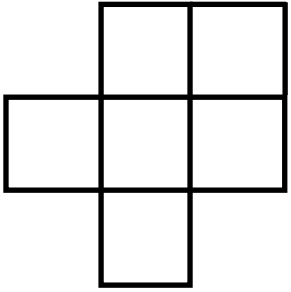

(え)

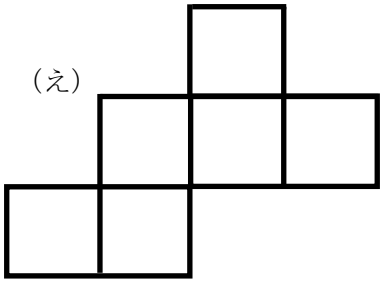

(お)

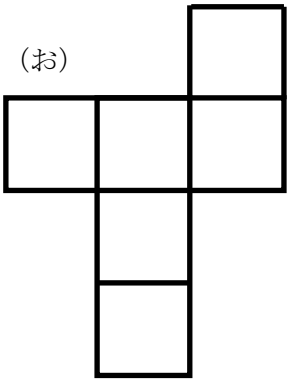

(か)

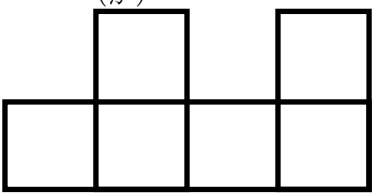

2年 10 (3)	Shape of a Box	___年 ___組 名前

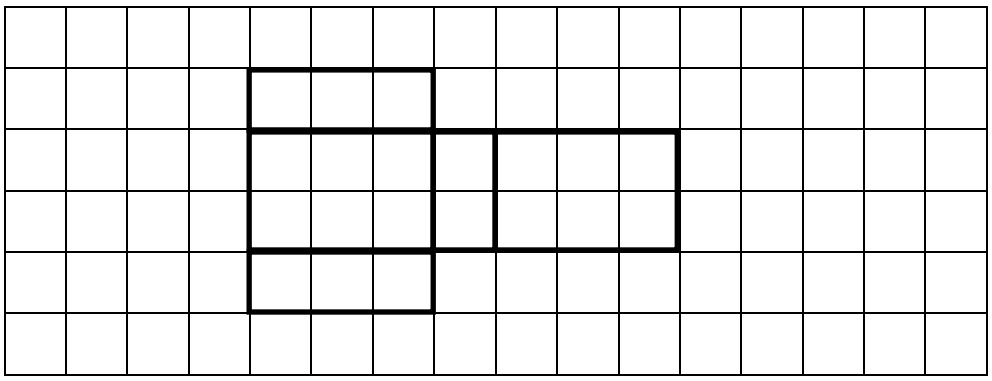

Add the missing faces to complete the box.

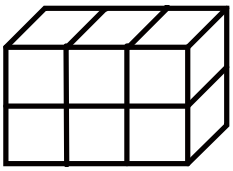

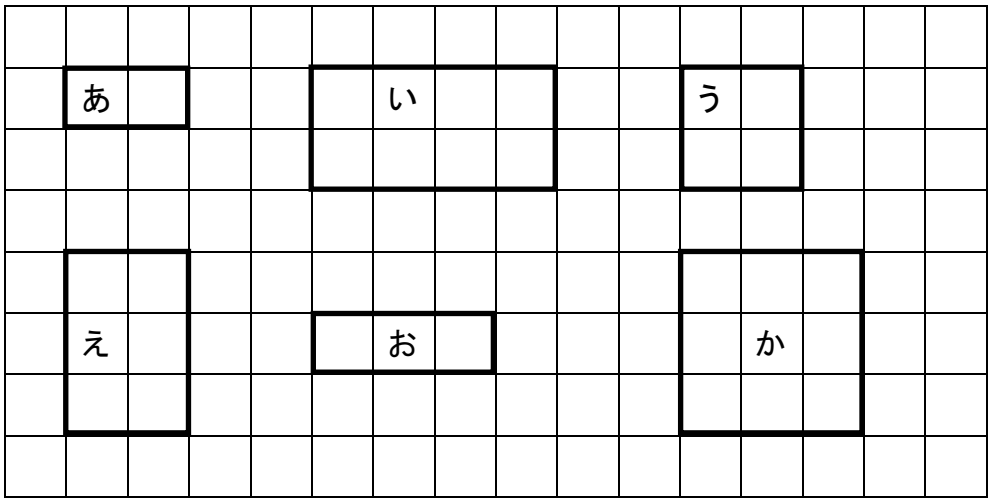

To make the box shown below, which faces and how many of them do you need?